Explorer - Currabinny Quiz

Today's Explorer Course, introduces the idea of a **Decision Point**.

The small purple circles on the map show the decision points. These will be marked on the terrain with a small Kite. At each decision point you need to stop and decide whether to go straight on, left or right.	

1) Paths/ Roads:- Write down what these symbols mean and explain the differences between them?

Symbol	Describe this

2) Match the Map symbols to the descriptions

No.	Map Symbol	Insert Matching Letter		Description
1			a	Earthwall – ditch/wall of earth
2			b	Earthbank – vertical earth slope
3			c	Single distinctive (Odd) tree – a tree that is different than surrounding trees, easier to identify by looking up.
4			d	Man made object (special feature can be signs or even rusted vehicles)
5			e	Rock face(small Cliff /crag a vertical rock)
6			f	Fence
7			g	Small knolls- tiny hills they tend to be mounds about 1m high
8			h	Building – (walls and roof are intact – a ruin is a different symbol)